Are you ready for Beast Academy 1D?

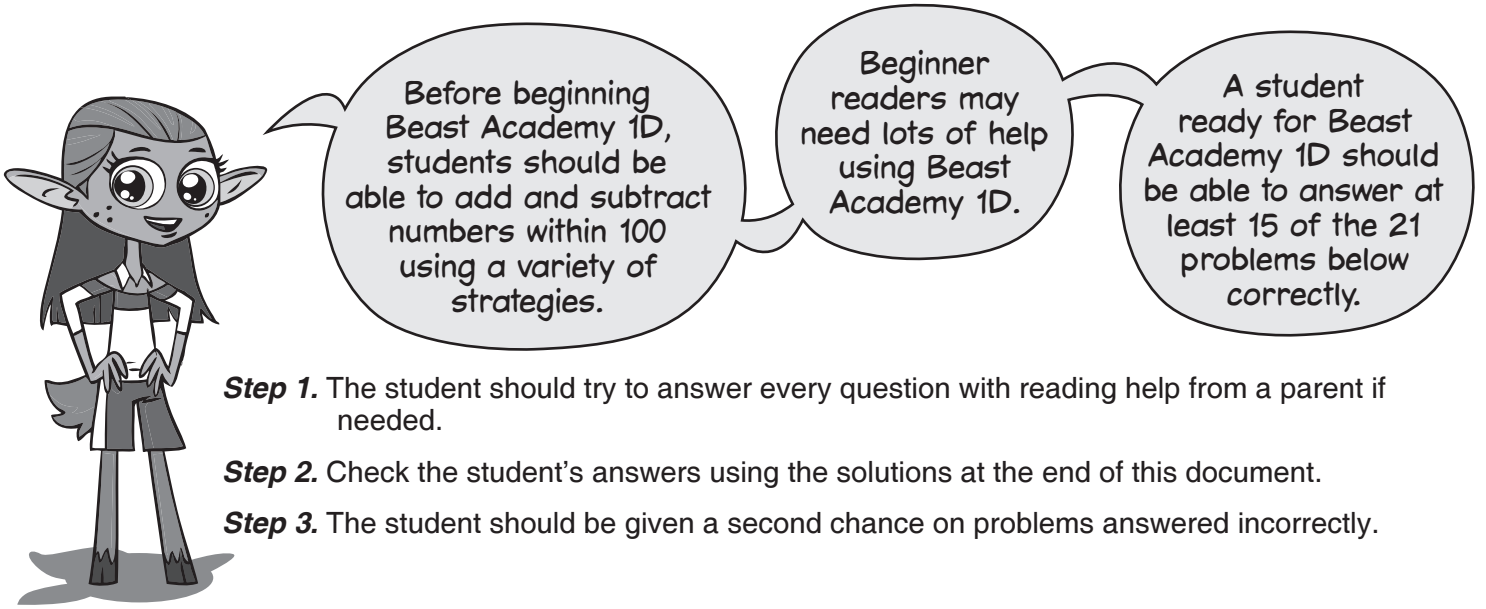

Step 1. The student should try to answer every question with reading help from a parent if needed.

Step 2. Check the student's answers using the solutions at the end of this document.

Step 3. The student should be given a second chance on problems answered incorrectly.

Fill in the blanks to make the equations below true.

1. $40+20=\square$

2. $50+30=\square$

3. $70-20=\square$

4. $90-30=\square$

5. $32+20=\square$

6. $47+\square=77$

7. $20+34=50+\square$

8. $39+37=40+\square$

9. $7+9+\square=20$

10. $56-29=\square-30$

© 2022, AoPS Incorporated.

Are you ready for Beast Academy 1D?

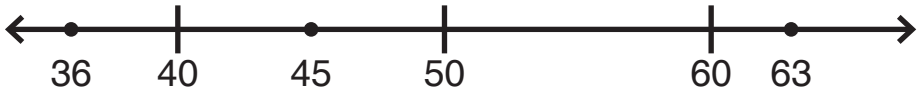

Use the number line above to help you find each distance below.

11. From 36 to 45 is _____ units.

12. From 45 to 63 is _____ units.

13. From 45 to 60 is _____ units.

14. From 36 to 63 is _____ units.

Fill the empty boxes to complete each pattern below.

15.

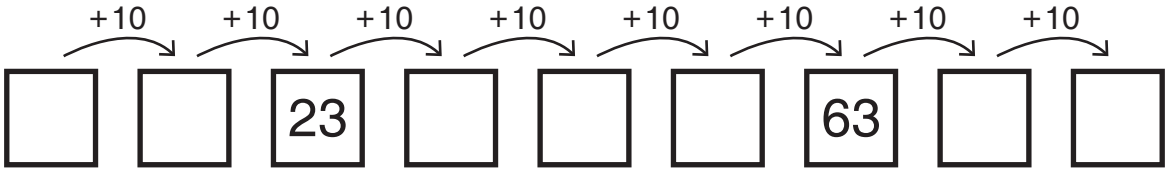

16.

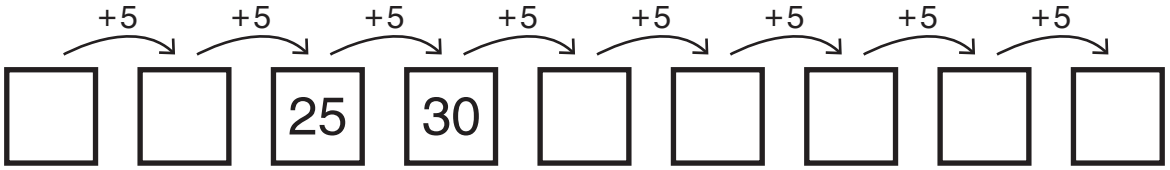

17.

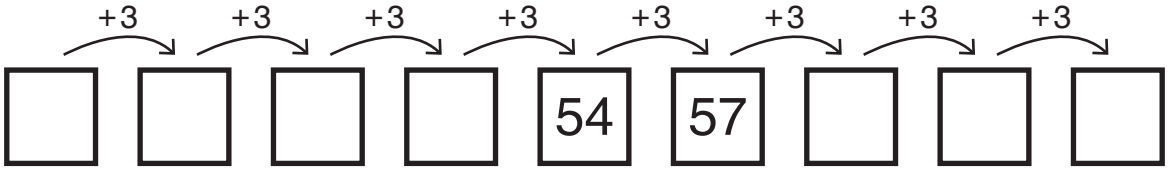

Place a <, >, or = in each circle below.

18. 10+20 ◯ 11+22

19. 38+39 ◯ 60+16

20. 35+53 ◯ 33+55

21. 23+24+25 ◯ 24+25+26

© 2022, AoPS Incorporated.